Year 4 – Measure – Problem solving with Mass

1. Which item do you think is closest in weight to 1 kilogram?

An elephant. A box of cereal. A pencil.

2. Which item do you think is closest in weight to 1 gram?

A pin. A plate. A chair.

True or false:

3. There are 1000 grams in a kilogram?
4. To convert grams into kilograms, you divide by 1000?
5. To convert kilograms into grams you multiply by 100?

6. Mr Morgan's bag is 2.17 kg. He wants to convert it into grams, can you help him?

7.

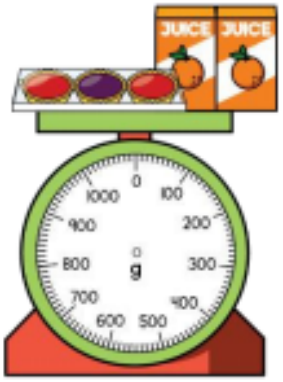

Three tarts weigh 210 g. Two orange juices weigh 200 g. Put a more than, less than or equal to sign (>, <, =) to complete the comparison below.

1 tart ☐ 1 orange

8.

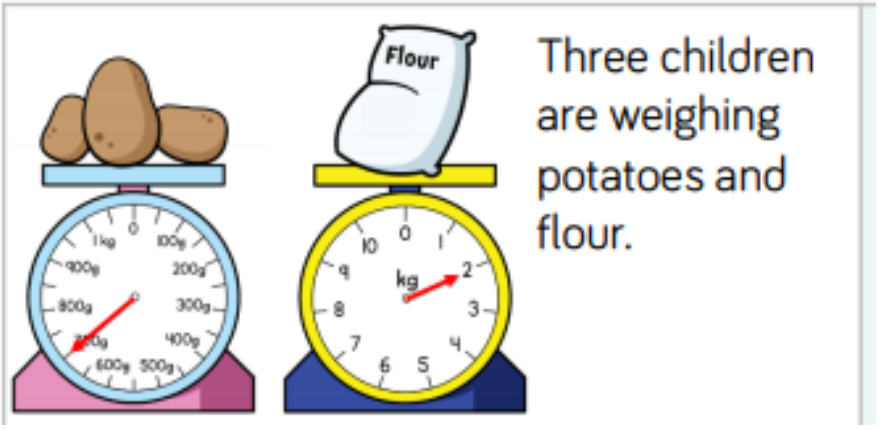

The potatoes weigh 700 grams. The flour weighs 2 kg.

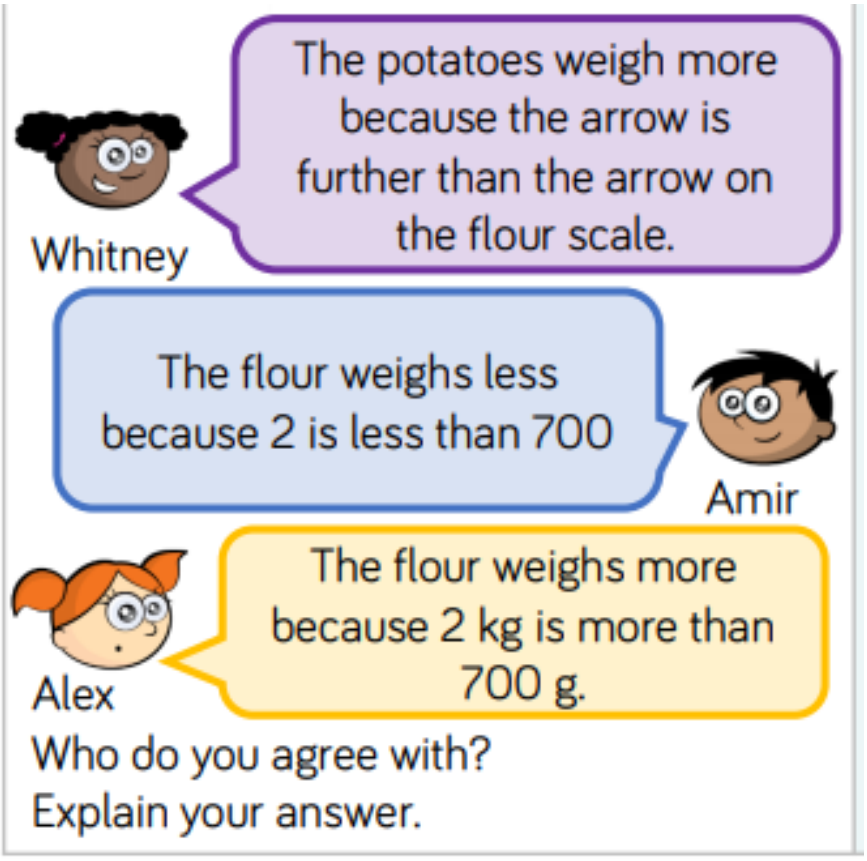

9.

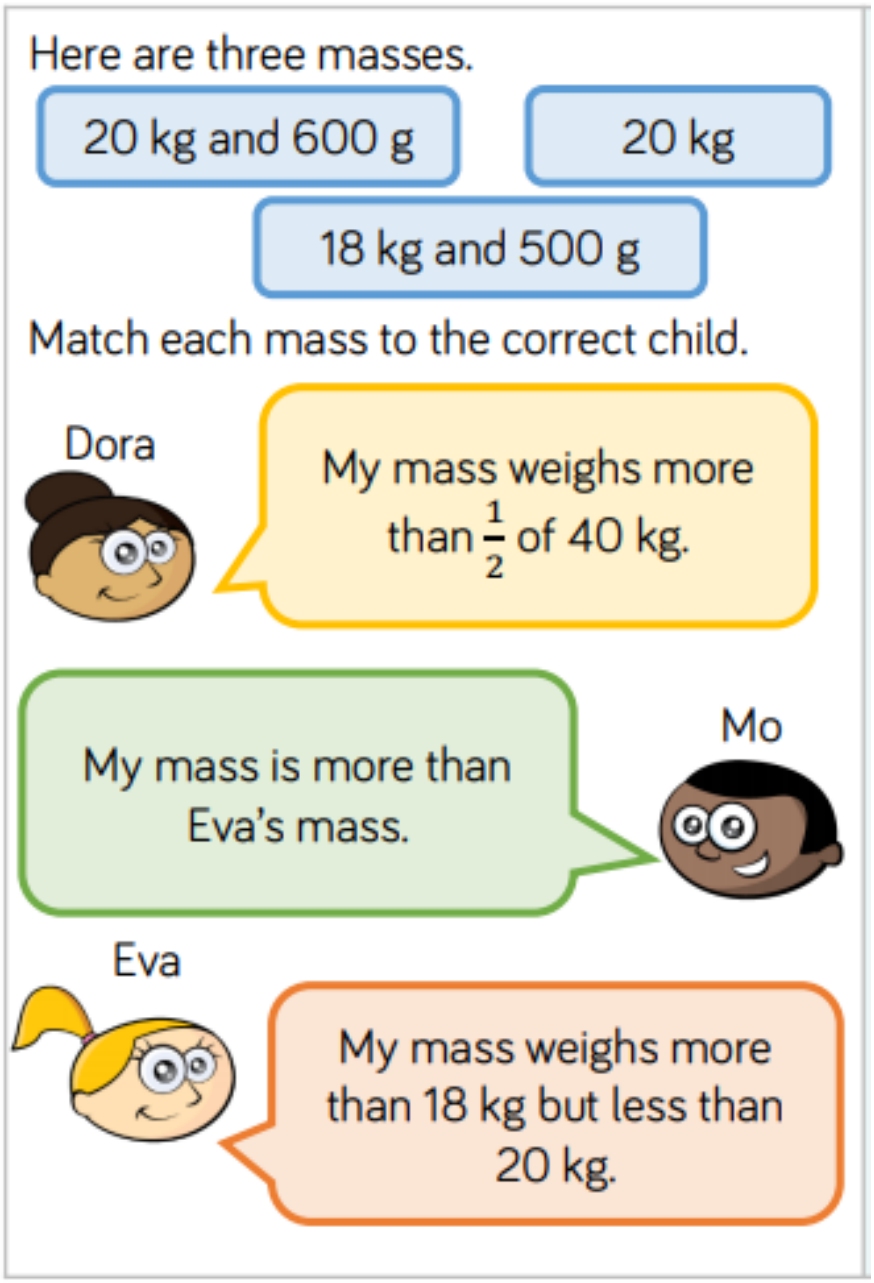

Draw lines to match each mass to the correct child.

Clue: Start with Eva, then Dora, then Mo.