Year 1 —Multiplication

Lesson 6 drawing doubles

Draw the double and count how many there are altogether.

1

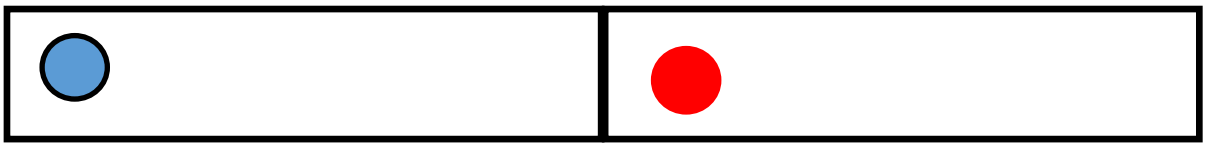

There are 2 altogether.

2

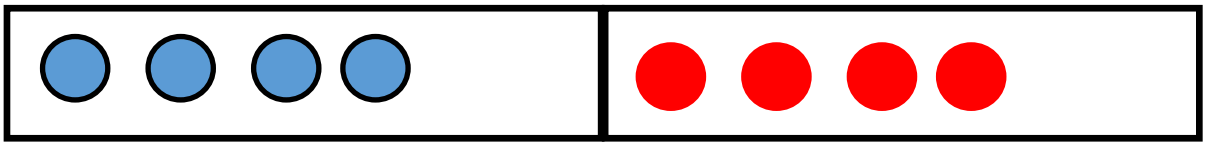

There are 8 altogether.

3

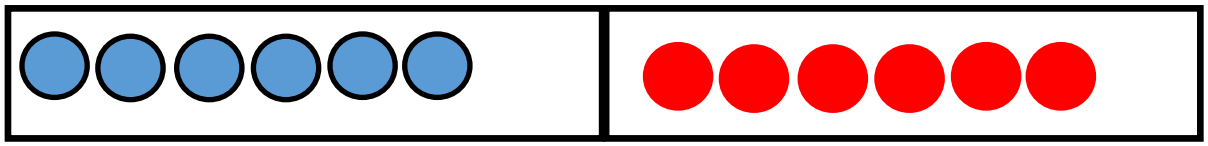

There are 12 altogether.

4

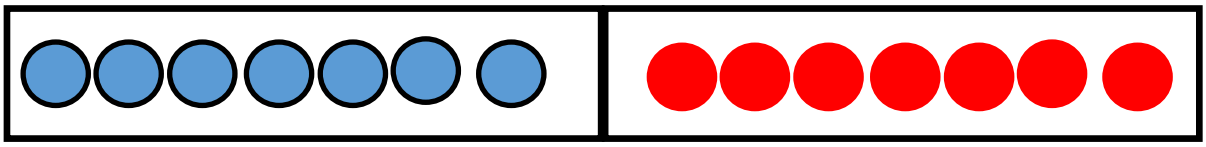

There are 14 altogether.