Year 1 —Multiplication

Lesson 2 counting equal groups

Count to find out how many there are altogether.

1

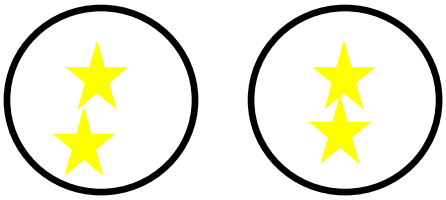

There are 2 groups.

There are 2 stars in each group.

There are 2 groups of 2.

There are 4 stars altogether.

2

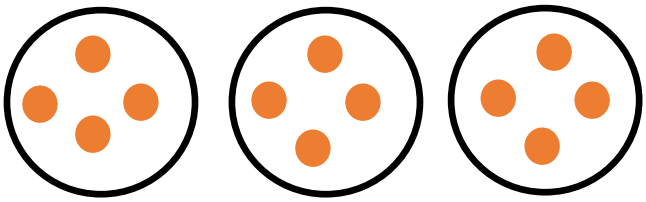

There are 3 groups.

There are 4 spots in each group.

There are 3 groups of 4.

There are 12 spots altogether.

3

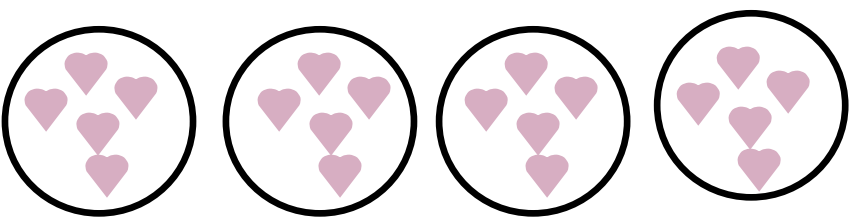

There are 4 groups.

There are 5 hearts in each group.

There are 4 groups of 5.

There are 20 hearts altogether.

4

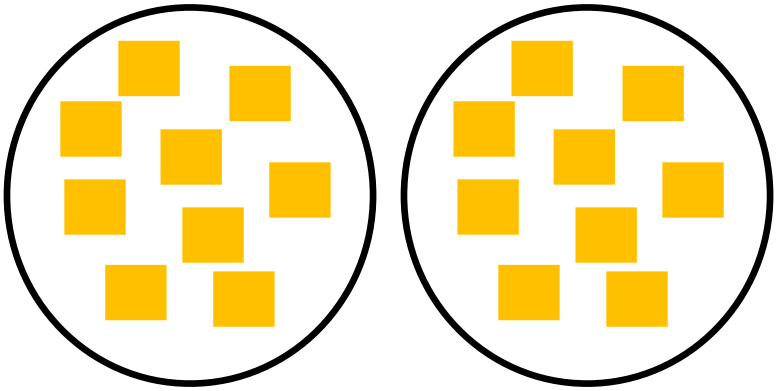

There are 2 groups.

There are 9 squares in each group.

There are 2 groups of 9.

There are 18 squares altogether.